Homework 12

Hand in: _____

Do not use a calculator for questions 1-6. You must show all your working out where the question number is **underlined**. For these questions stating an answer without showing a written method will not score a mark.

1. Add together the following numbers. 75 and 173	**2.** Find the difference between 213 and 48
3. 154 x 7	**4.** 548 ÷ 4 =

5. What is ⅜ of 72?	6. Which is larger 540m or 0.8km?
7. What time is shown on the clock face? 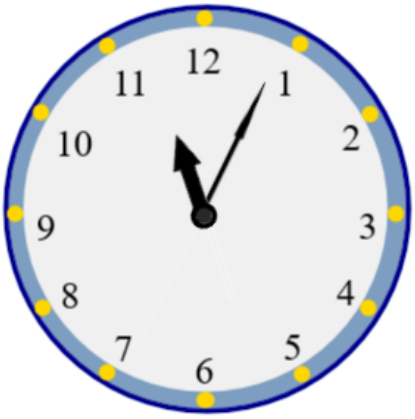	8. Plot the coordinates (1,-4) on the grid. 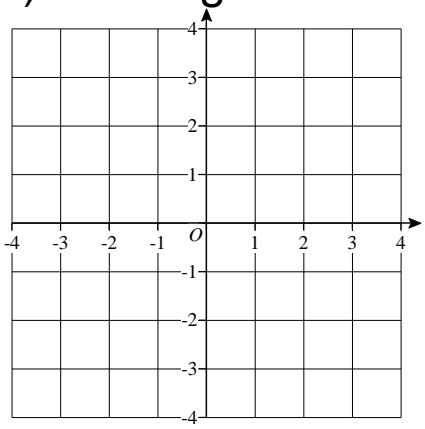
9. What is 26% of 420?	10. Write the fraction in its simplest form: $\frac{51}{60}$

Gold:

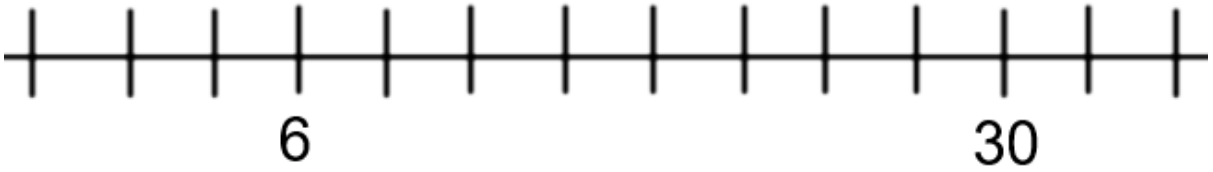

Mark each of the following numbers on the number line below:
0, 12 and 21

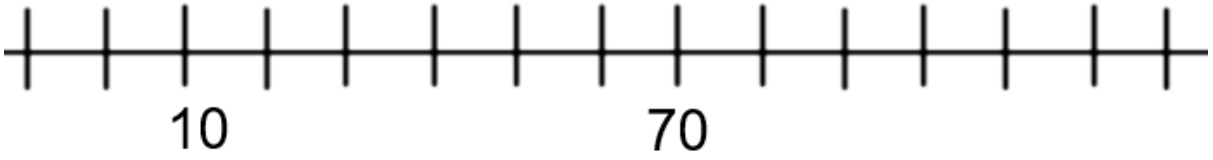

Mark each of the following numbers on the number line below:
25, 50 and 110

Silver:

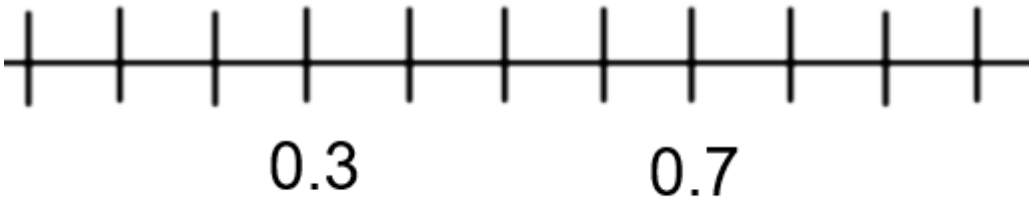

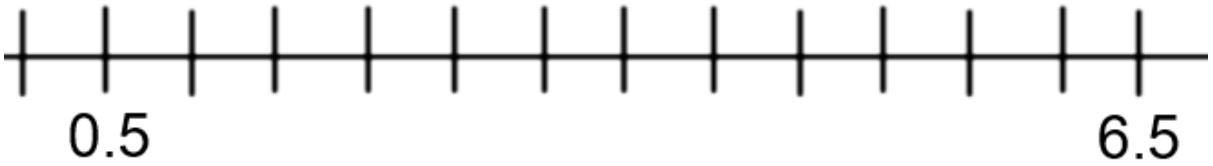

Complete the number lines. Labelling every marked point.

Bronze:

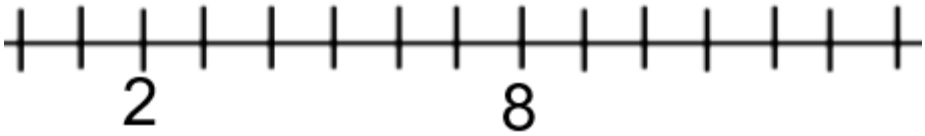

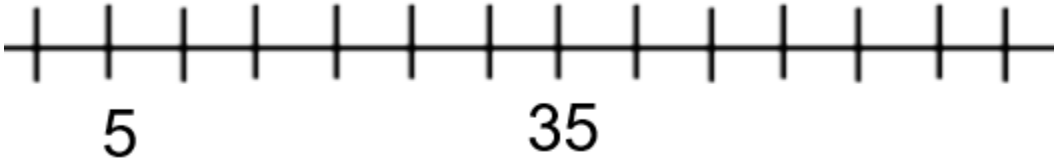

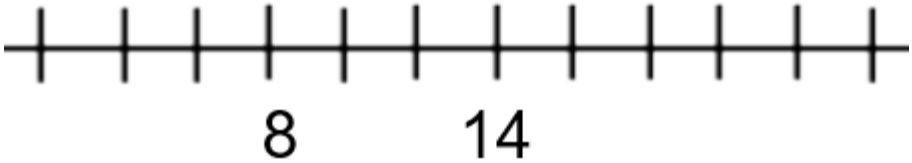

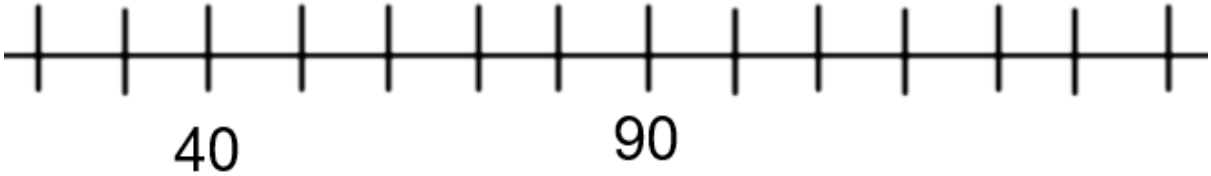

Complete the number lines. Labelling every marked point.