Homework 12

Hand in: _____

Do not use a calculator for questions 1-6. You must show all your working out where the question number is **underlined**. For these questions stating an answer without showing a written method will not score a mark.

1. Add the following numbers together; 1.03, 0.023 and 3.021	**2.** Find the difference between the following numbers; 1.054 and 0.508
3. 216 x 12 =	**4.** 214 ÷ 6 =

5. ¾ of an amount is 42. What is the amount?	6. Convert 2500mm to metres.
7. Write 0325 using 12 hour clock notation.	8. Draw the line y = -2 on the axes. 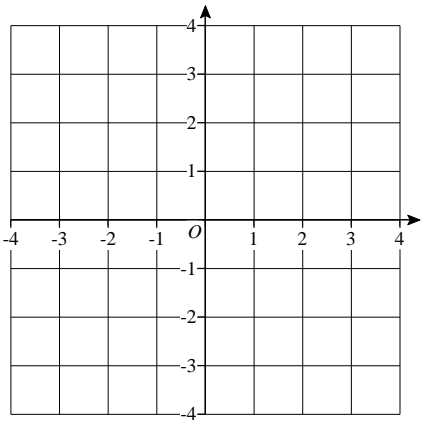
9. Decrease 450 by 65%	10. Write 96% as a fraction in its simplest form.

Gold:

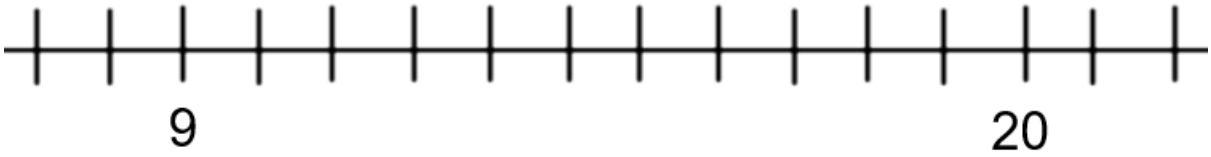

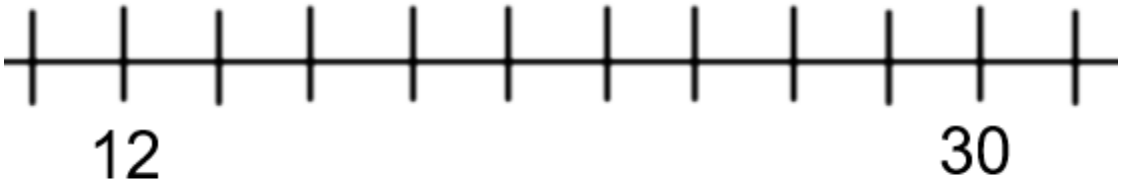

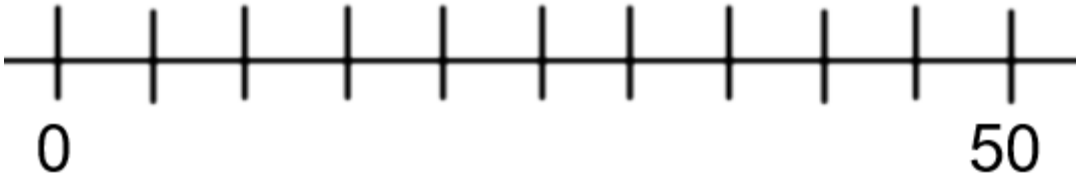

On each of the number lines below draw an arrow pointing to 15.

Silver:

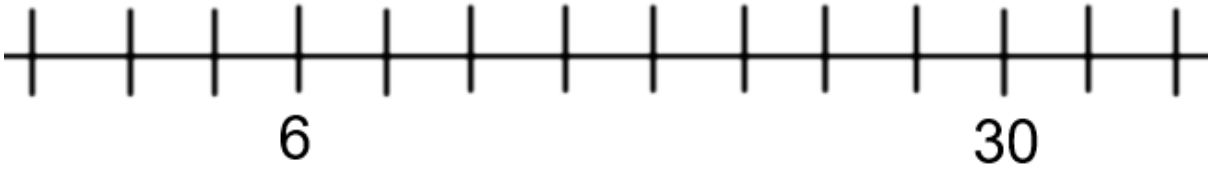

Mark each of the following numbers on the number line below:
0, 12 and 21

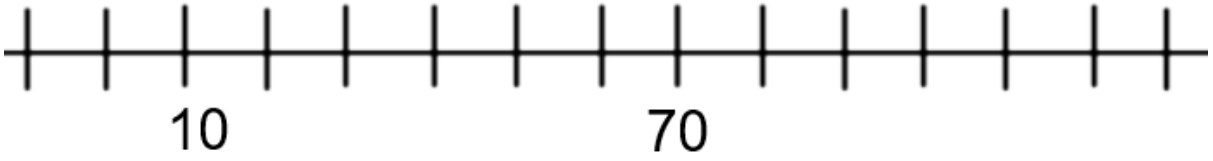

Mark each of the following numbers on the number line below:
25, 50 and 110

Bronze:

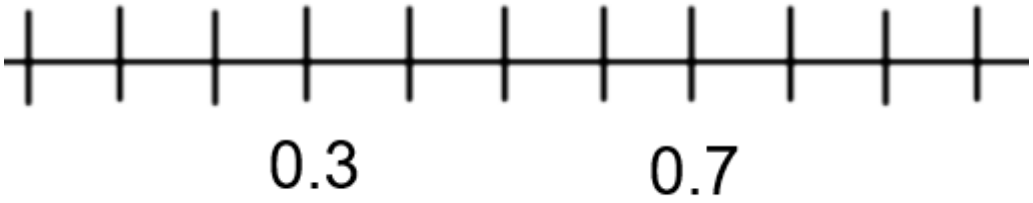

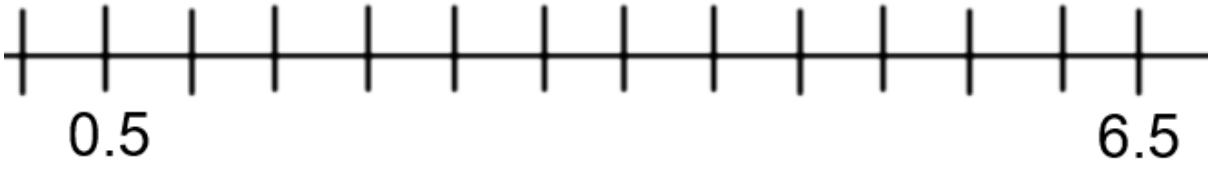

Complete the number lines. Labelling every marked point.